Using the multiplication symbol

Write a multiplication sentence for each array.

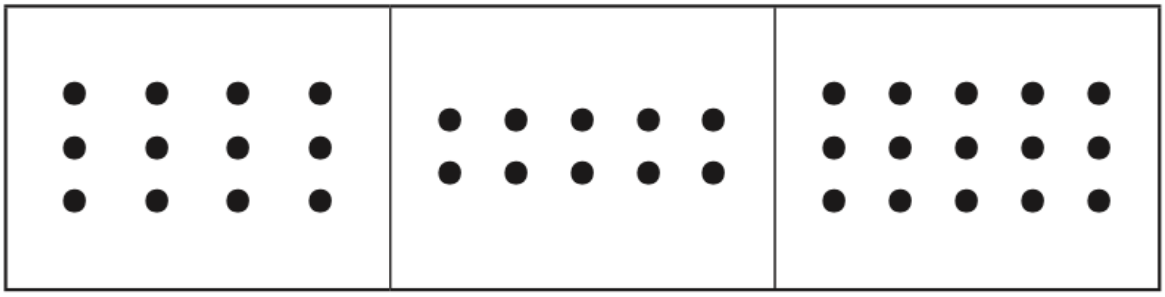

3 x 4 = 12 or 4 x 3 = 12		

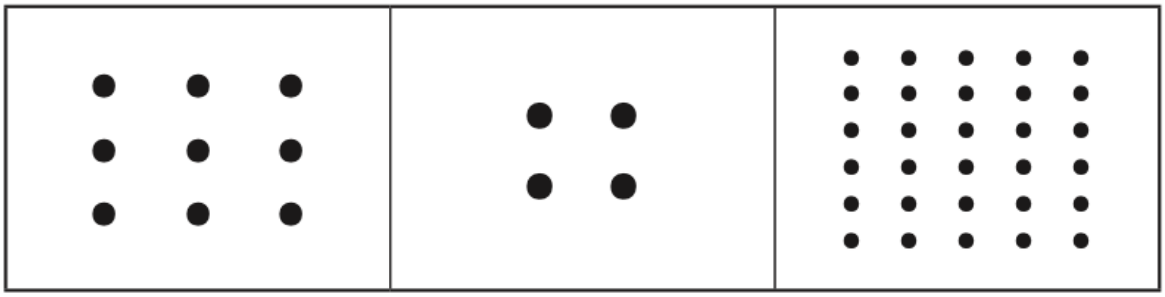

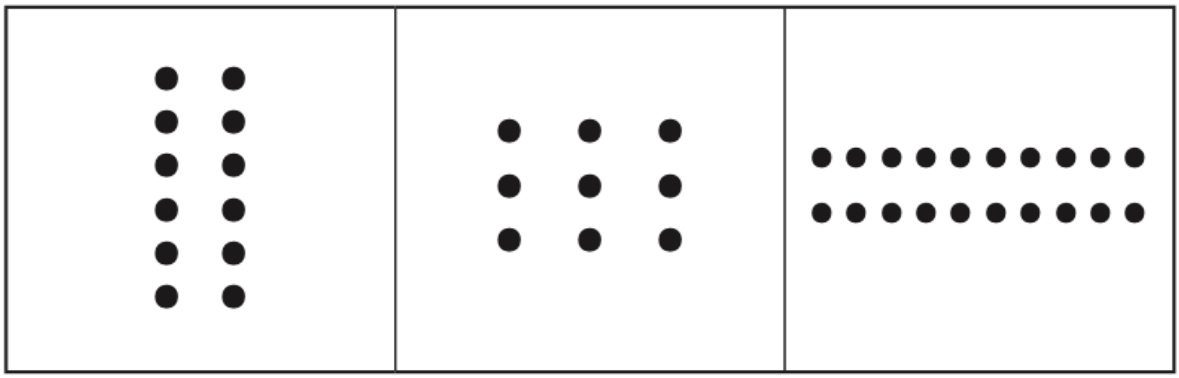
