22.01.2021

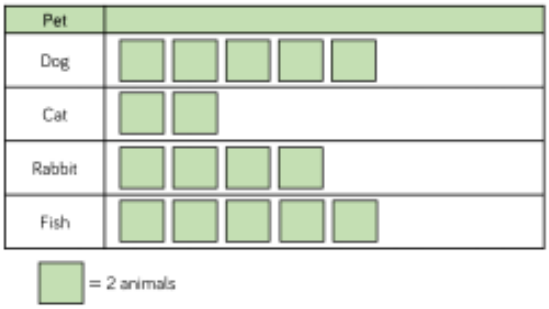

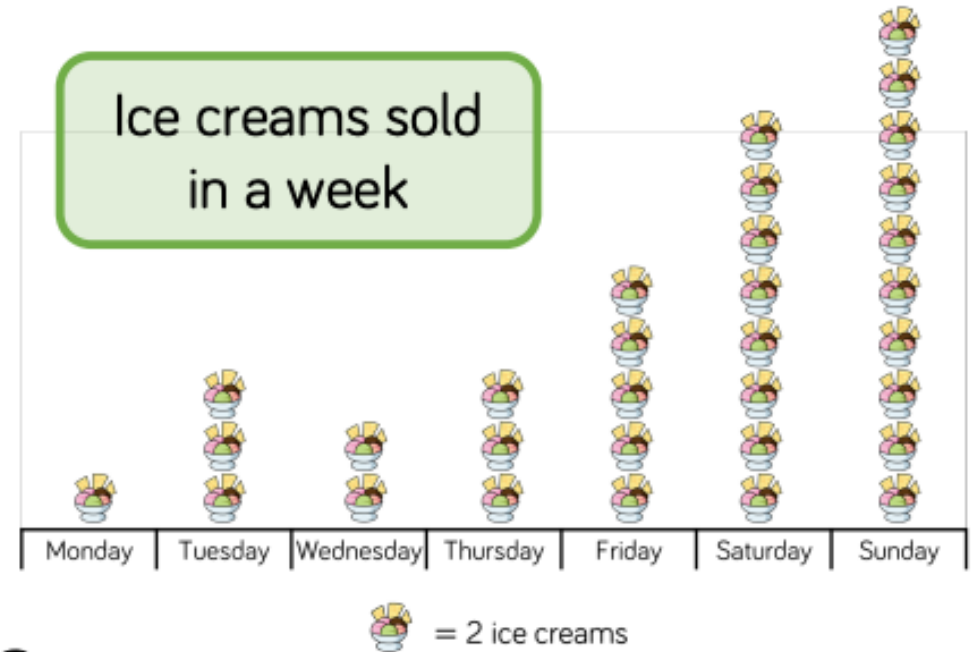

Use the tally chart to complete the pictogram.

Pet	Tally
Dog	𝍸 𝍸
Cat	𝍸 𝍸 IIII
Rabbit	𝍸 𝍸 II
Fish	𝍸 𝍸 𝍸 I

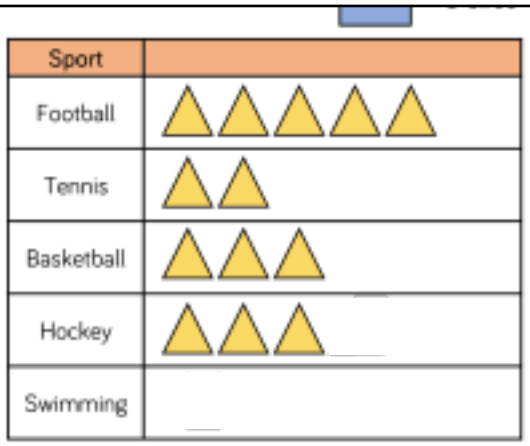

True or False (Why?)

Three ice creams were sold on Tuesday.

Which is the most popular sport?

How many children voted for football and swimming altogether?